One More and One Less Groups up to 10

Can you find 1 more and 1 less?

Example:

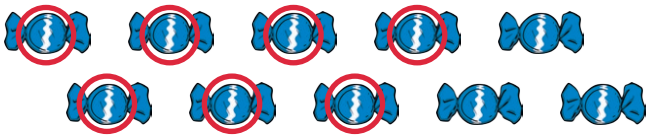

I have 6 sweets. Show me 1 more. **<u>1 more than 6 is 7.</u>**

1.

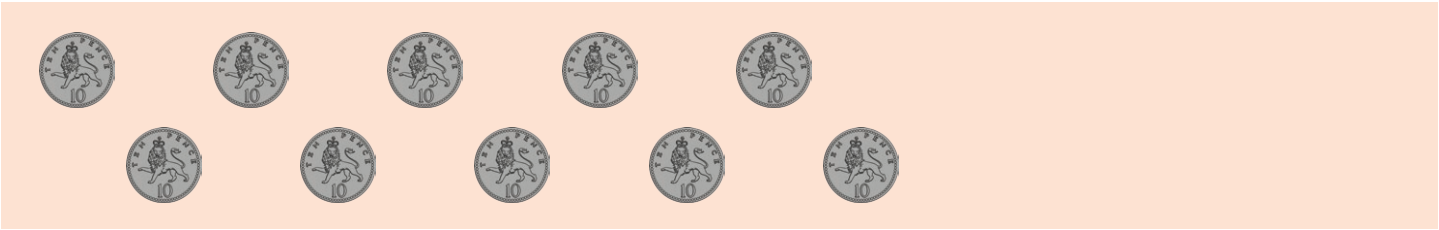

I have 5 coins. Show me 1 less. _____

2.

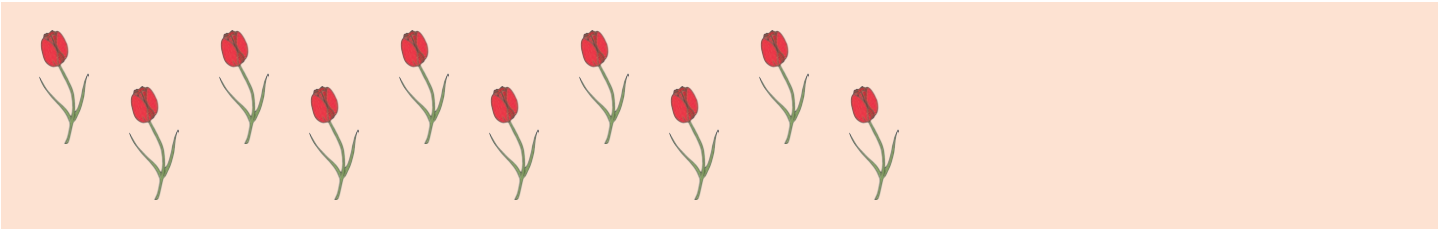

I have 5 flowers. Show me 1 more. _____

3.

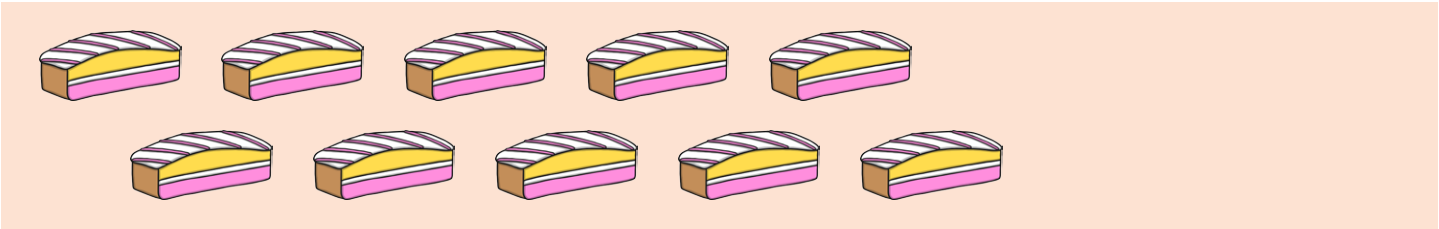

I have 1 cake. Show me 1 more. _____

One More and One Less Groups up to 10

4.

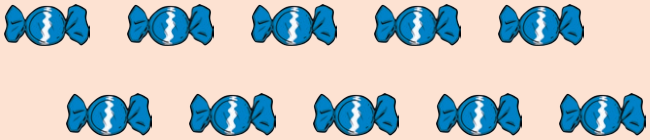

I have 9 sweets. Show me 1 less. _____

5.

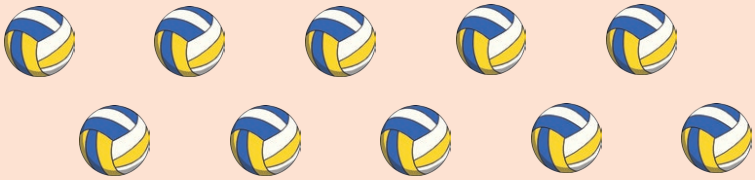

I have 3 balls. Show me 1 less. _____

6.

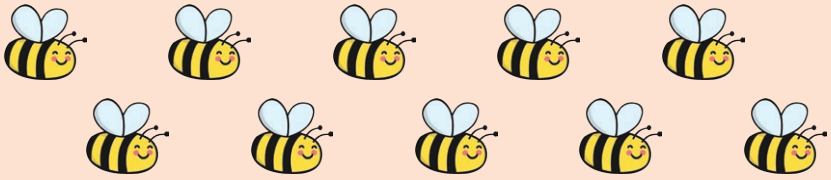

I have 6 bees. Show me 1 less. _____

7.

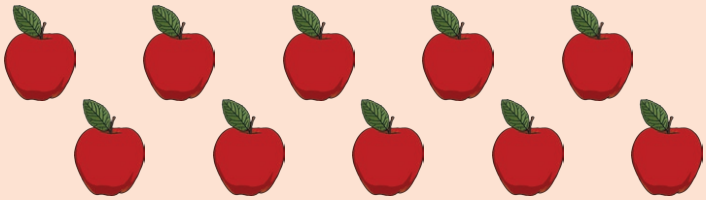

I have 4 apples. Show me 1 more. _____

One More and One Less Groups up to 10

8.

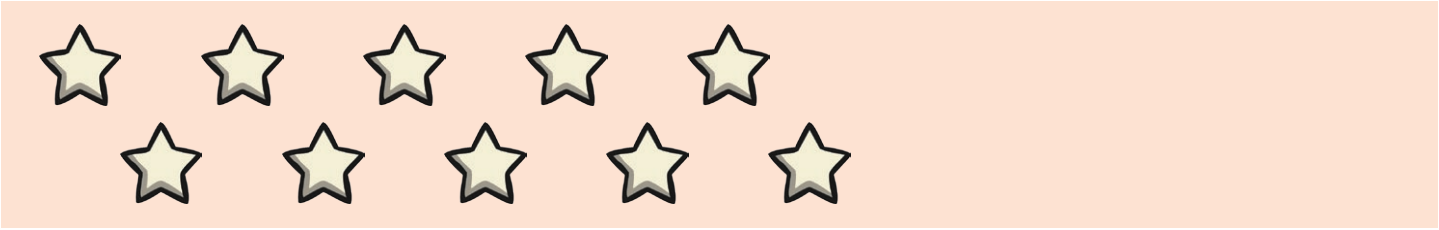

I have 4 stars. Show me 1 less. _____

9.

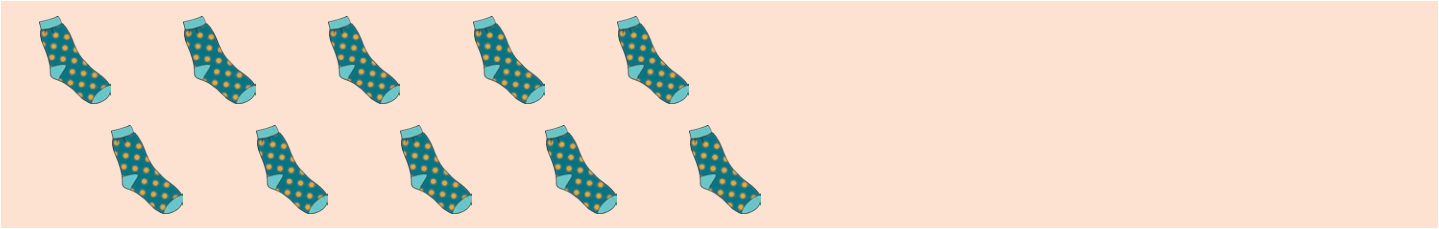

I have 8 pairs of socks. Show me 1 less. _____

10.

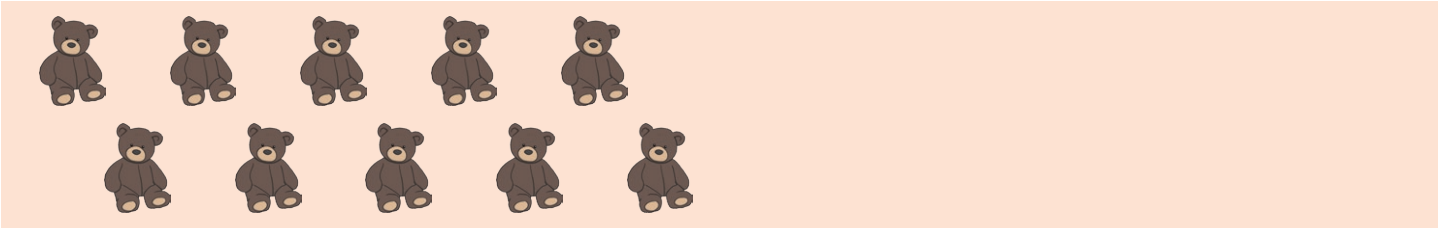

I have 3 teddy bears. Show me 1 more. _____

One More and One Less Groups up to 10 - Answers

1.

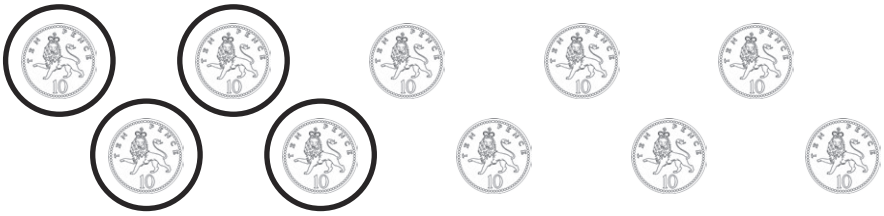

I have 5 coins. Show me 1 less. **1 less than 5 is 4.**

2.

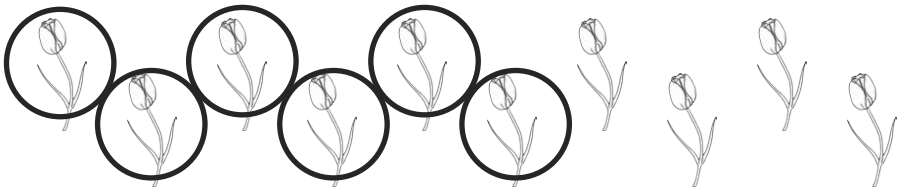

I have 5 flowers. Show me 1 more. **1 more than 5 is 6.**

3.

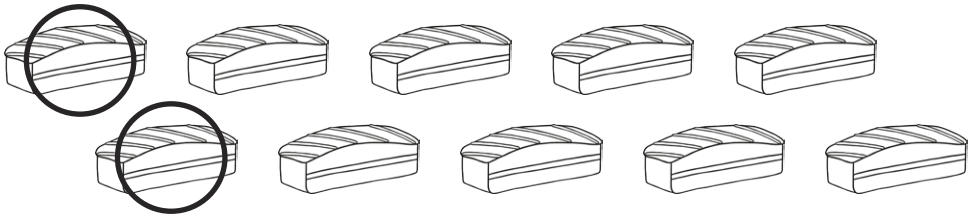

I have 1 cake. Show me 1 more. **1 more than 1 is 2.**

4.

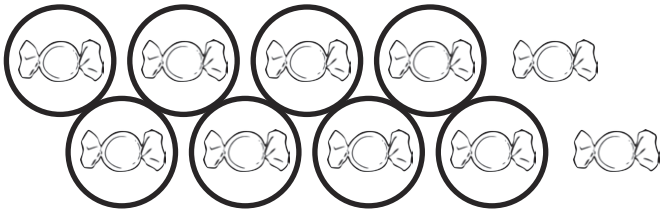

I have 9 sweets. Show me 1 less. **1 less than 9 is 8.**

One More and One Less Groups up to 10 - Answers

5.

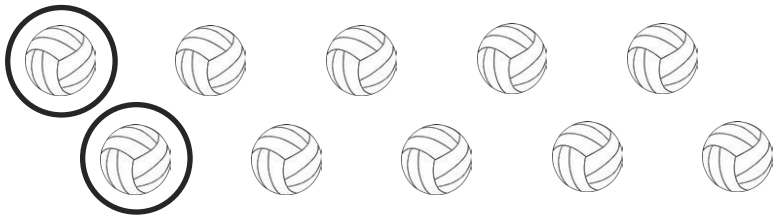

I have 3 balls. Show me 1 less. **1 less than 3 is 2.**

6.

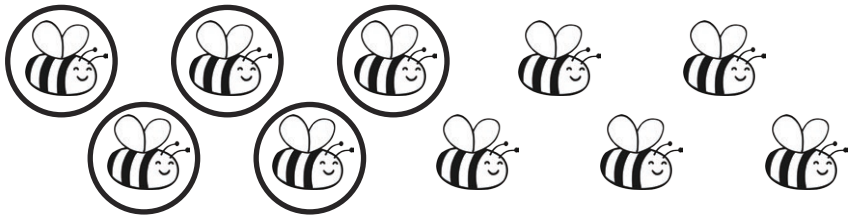

I have 6 bees. Show me 1 less. **1 less than 6 is 5.**

7.

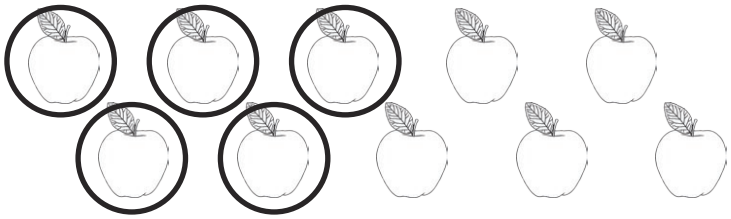

I have 4 apples. Show me 1 more. **1 more than 4 is 5.**

8.

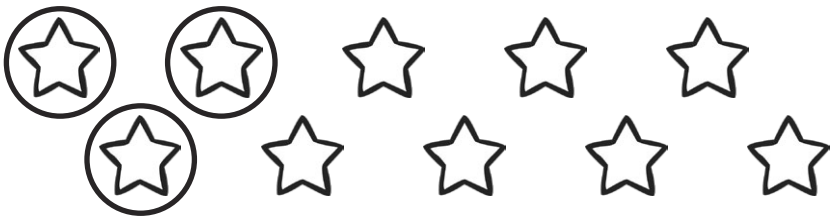

I have 4 stars. Show me 1 less. **1 less than 4 is 3.**

One More and One Less Groups up to 10 - Answers

9.

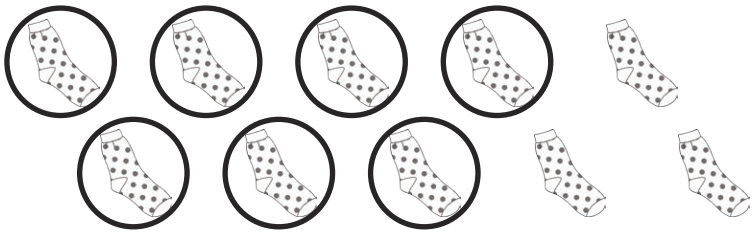

I have 8 pairs of socks. Show me 1 less. **1 less than 8 is 7.**

10.

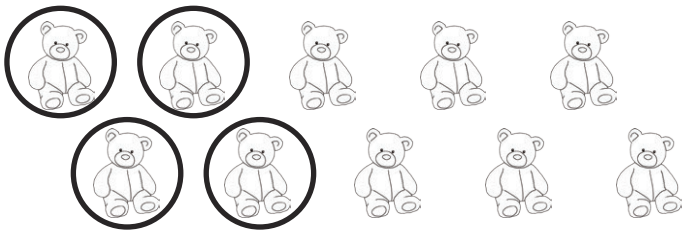

I have 3 teddy bears. Show me 1 more. **1 more than 3 is 4.**